Maths

To add equal groups

Miss Charlton, Mrs Bramble and Miss Sidhu

Independent Task

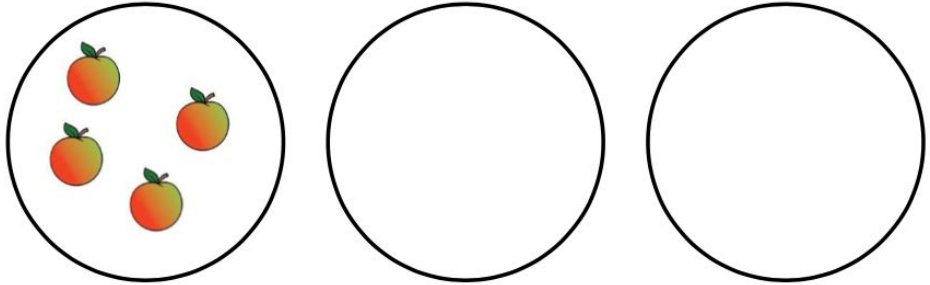

Apples come in bags of four. Goldilocks buys three bags of apples. How many apples does she have in total?

4 + 4 + 4 = ☐

Independent Task

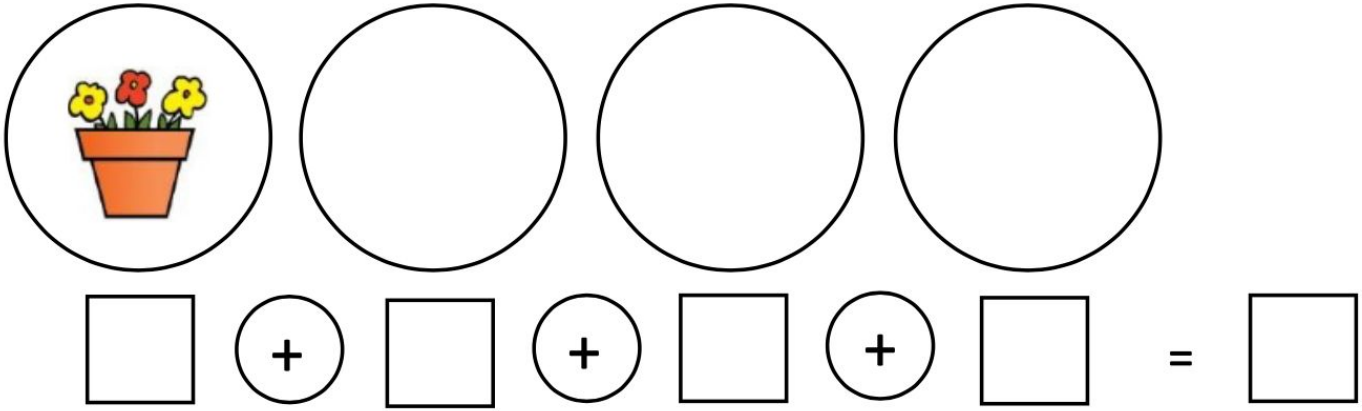

There are three flowers in each pot. How many flowers are there altogether in four pots?

Answers

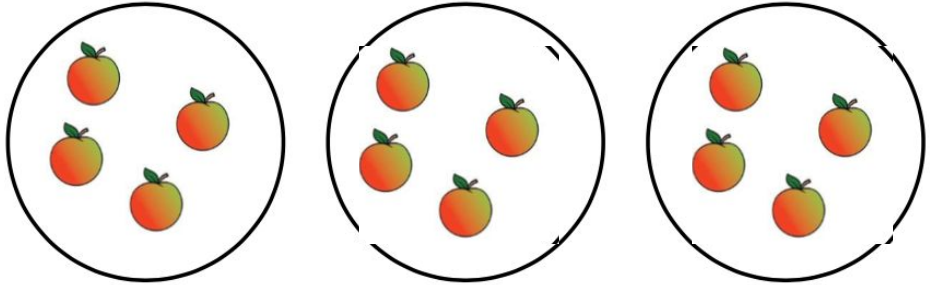

Apples come in bags of four. Goldilocks buys three bags of apples. How many apples does she have in total?

4 + 4 + 4 = 12

Answers

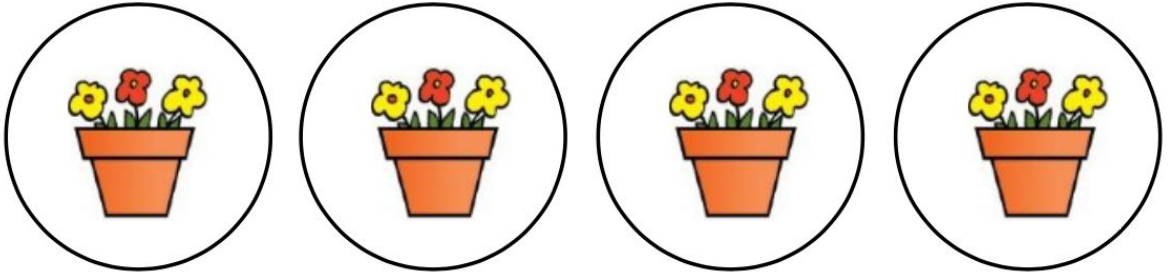

There are three flowers in each pot. How many flowers are there altogether in four pots?

$$3 + 3 + 3 + 3 = 12$$